How many?

Name _____

Write the number showing how many	
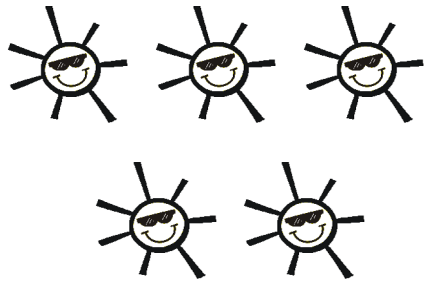 _5_	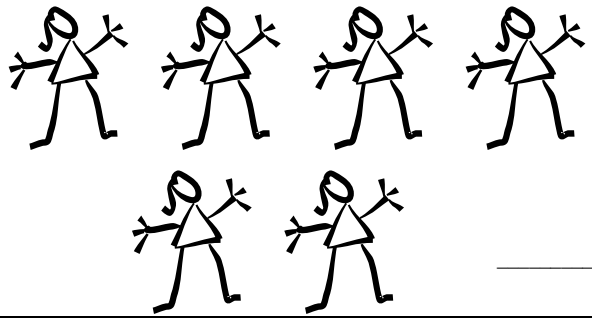 _____
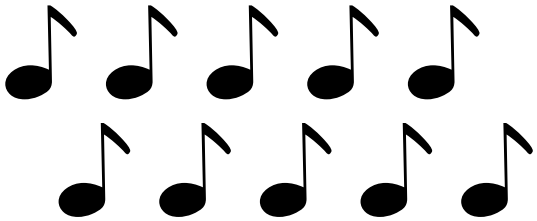 _____	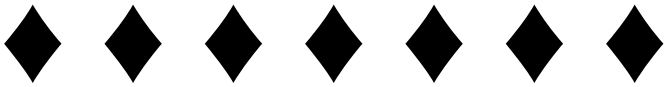 _____
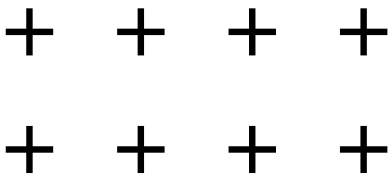 _____	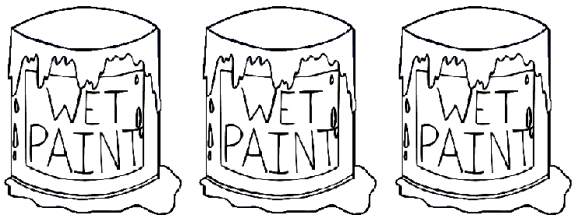 _____
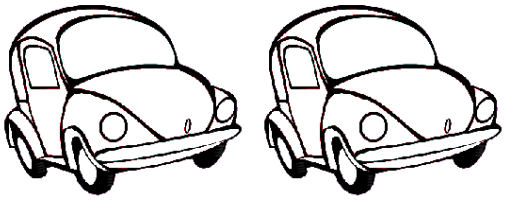 _____	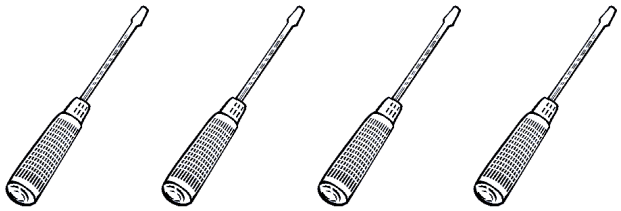 _____

Worksheet provided by The Coloring Page Source. http://www.coloringpagesource.com

Graphic ©2009 JupiterImages Corp.

How Many? answer key

Write the number showing how many	
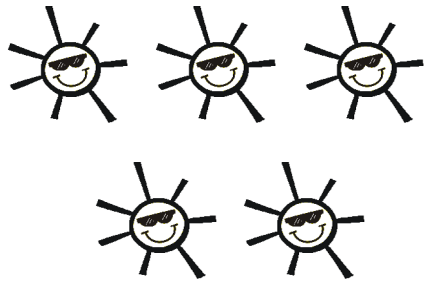 _5_	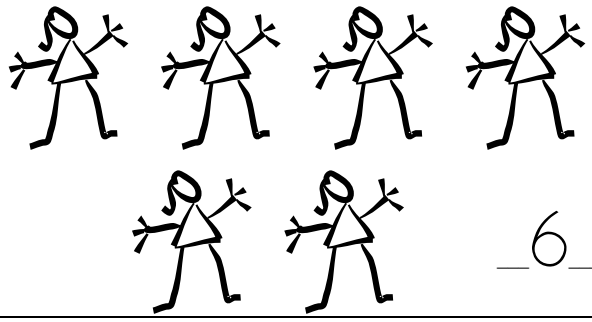 _6__
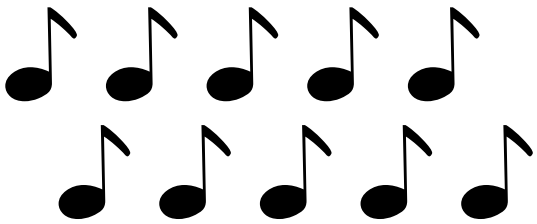 _10_	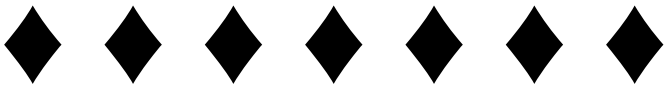 __7__
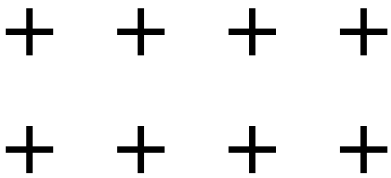 __8__	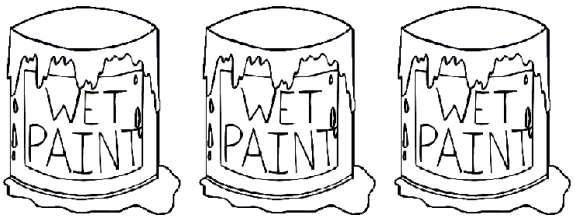 __3__
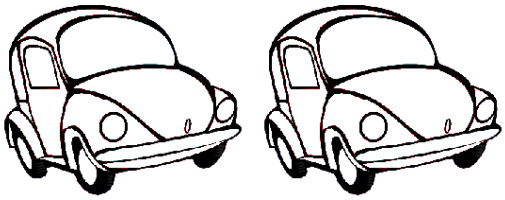 _2_	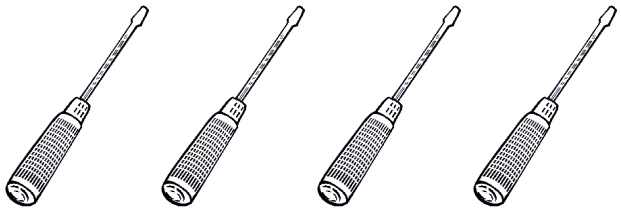 _4_

Graphic ©2009 JupiterImages Corp.