Name _____

Larger or smaller?

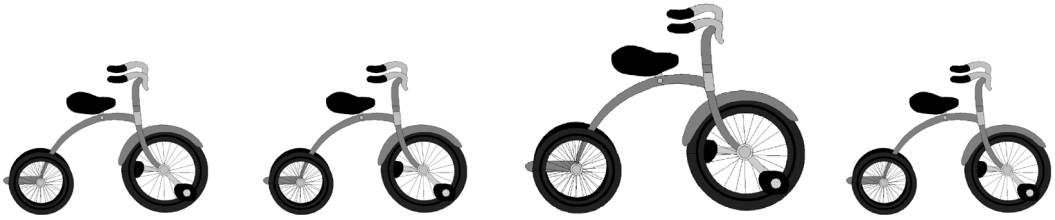

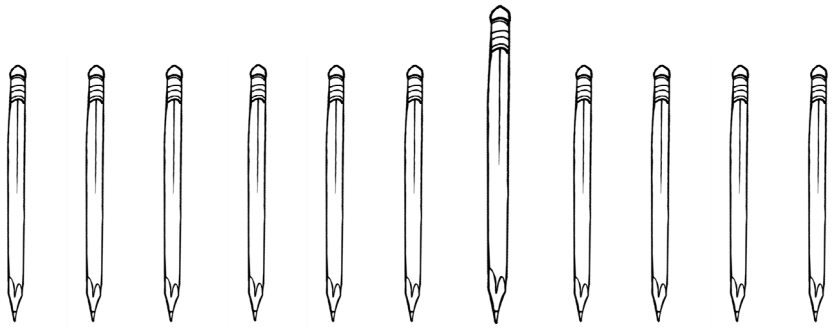

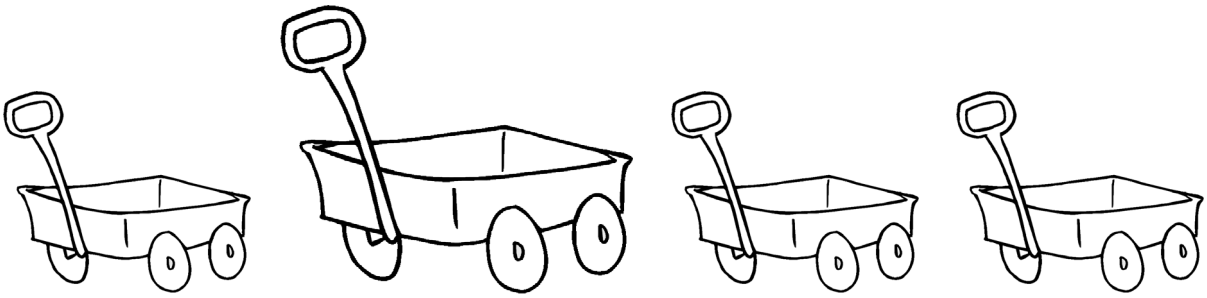

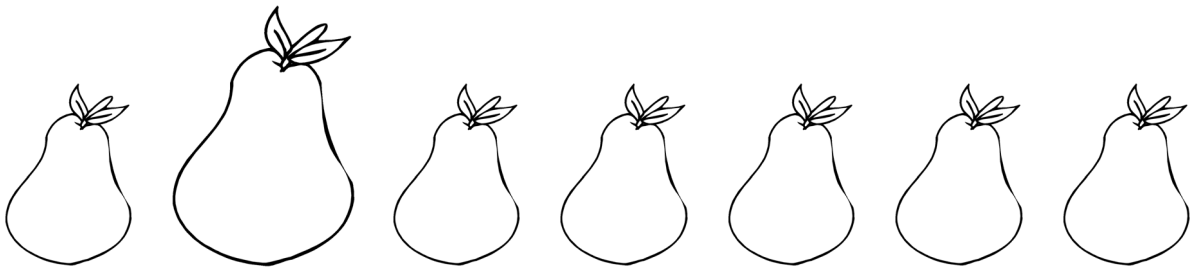

Circle the picture that is the largest.

Copyright ©2011 Coloring Page Source. All rights reserved.

www.coloringpagesource.com
Graphic ©2011 Jupiterimages Corp.

larger or smaller answer key

Larger or smaller?

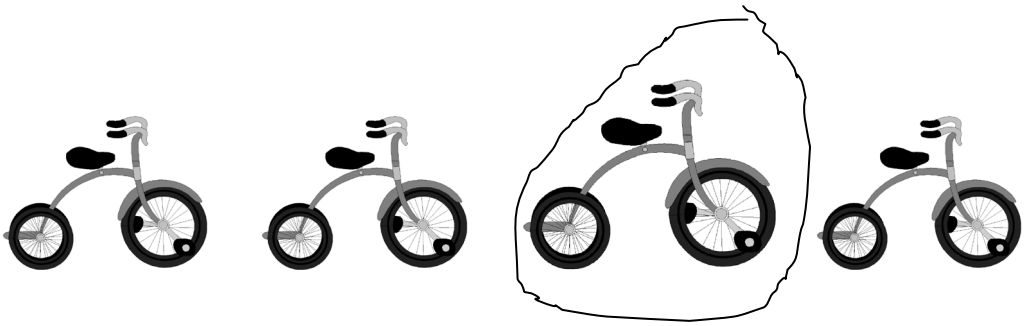

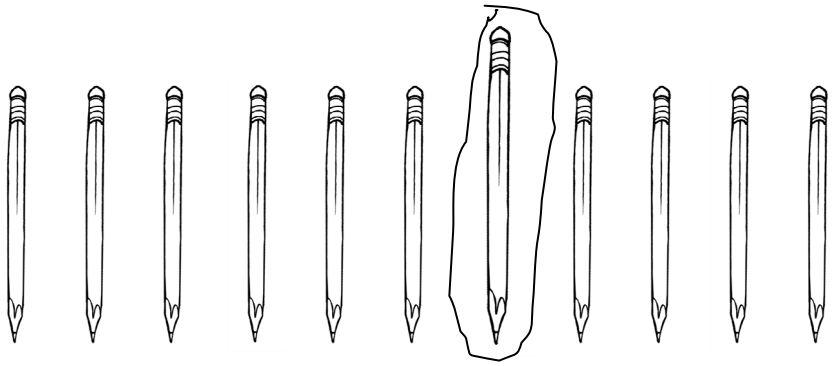

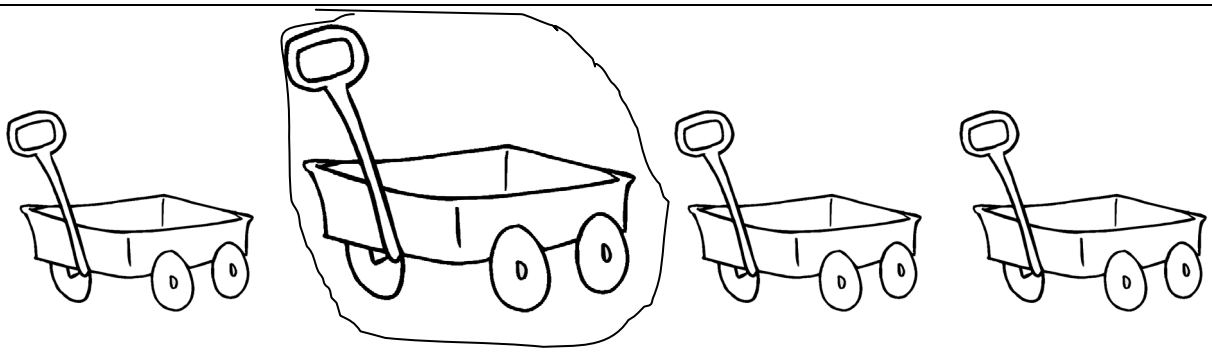

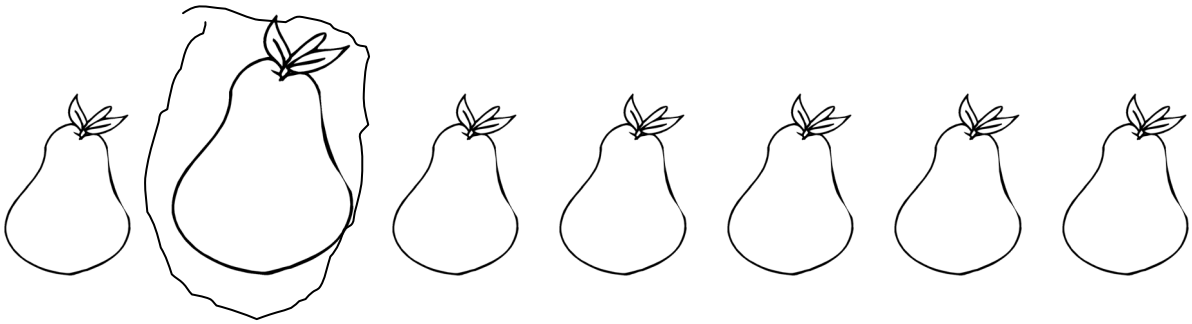

Circle the picture that is the largest.

Copyright ©2011 Coloring Page Source. All rights reserved.

www.coloringpagesource.com

Graphic ©2011 Jupiterimages Corp.