Clock Time

Name _____

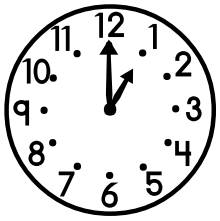

Look at each clock and write the time.

1:00

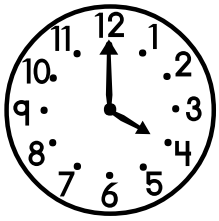

_____:_____

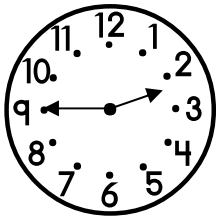

_____:_____

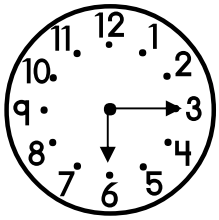

_____:_____

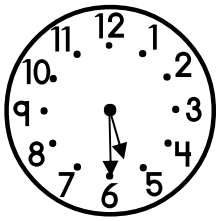

_____:_____

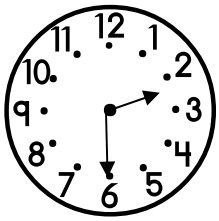

_____:_____

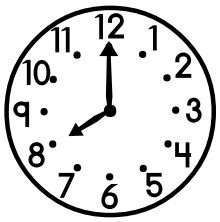

_____:_____

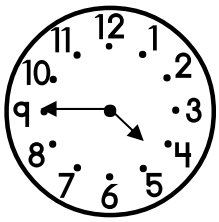

_____:_____

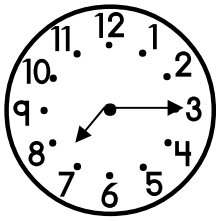

_____:_____

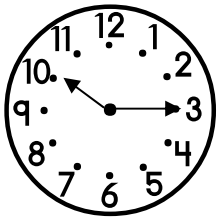

_____:_____

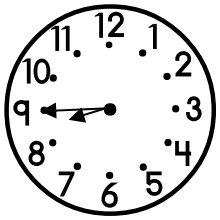

_____:_____

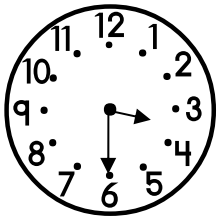

_____:_____

Clock Time Answer Key

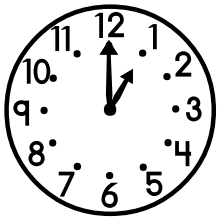

Look at each clock and write the time.

1:00

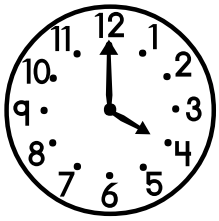

4:00

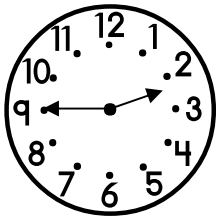

2:45

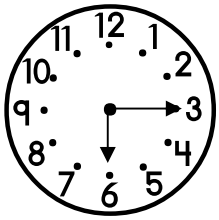

6:15

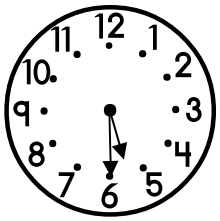

5:30

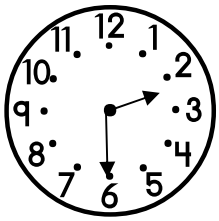

2:30

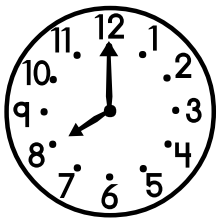

8:00

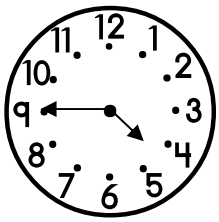

4:45

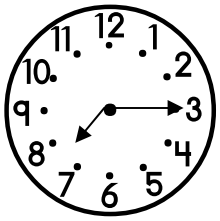

7:15

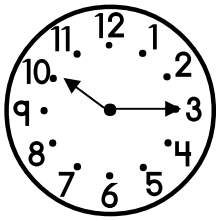

10:15

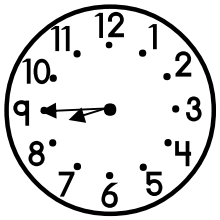

8:45

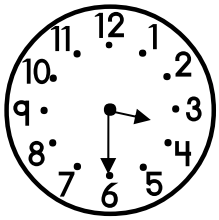

3:30